Math 2 Name: _____KEY_____

Unit 8.6 Composite Solids KEY

Period: _____

Then find the surface area and volume of each shape to the nearest tenth.

1)

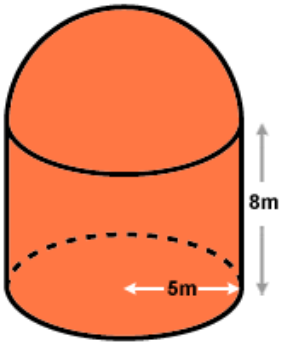

2)

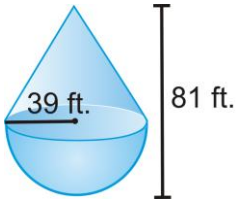

3)

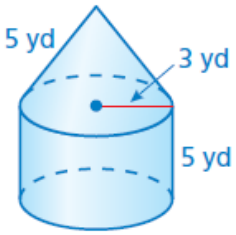

Did you really think that I would put the answers here?

You silly goose, figure it out on your own, ha ha ha!!