Secondary Math 1 Period: _____ Name: _____

Unit 1.6 Inequalities Interval Notation

Complete the following table.

#	Inequality	Graph	Interval Notation
1		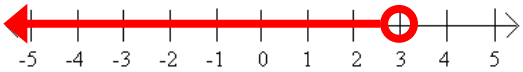	
2	$x > -6$		
3		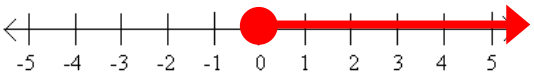	
4	$x < -5$		
5			$[-6, \infty)$
6		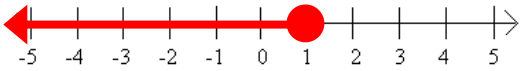	
7	$x > 5$		
8			$(-3, \infty)$
9			$(-\infty, -2]$
10	$x \leq -2$		
11		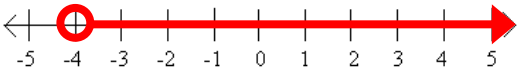	
12	$x \geq -1$		
13			$(-\infty, 4)$